Comprendre le volume : les unités cubes

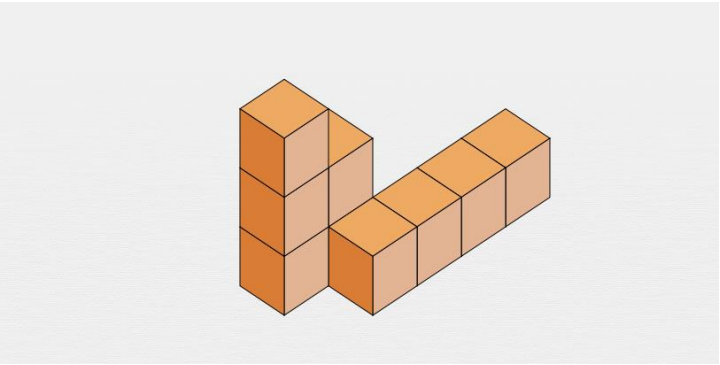

Combien d'unités cubes contient la figure ?

Réponse :

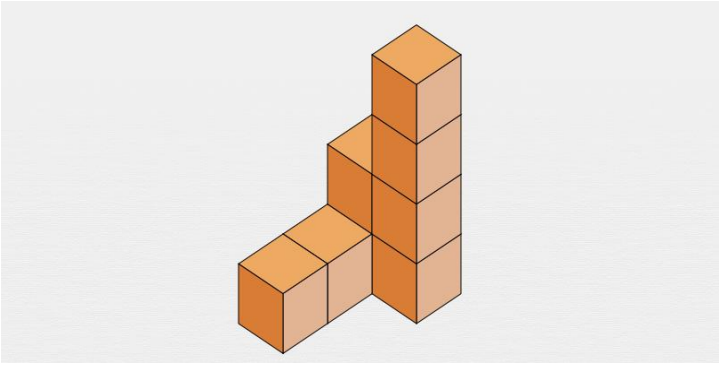

Réponse :

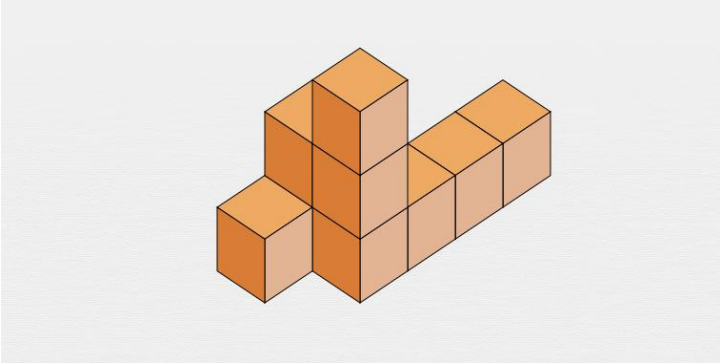

Réponse :

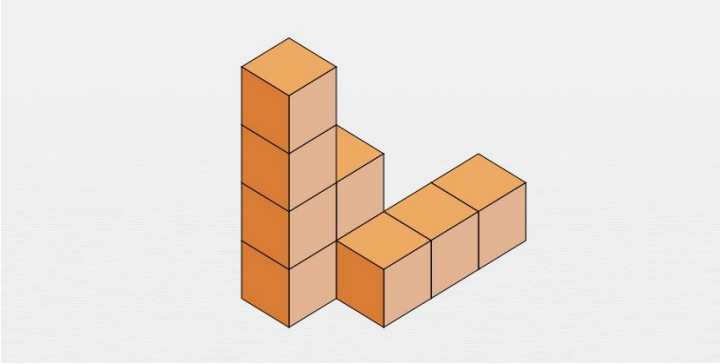

Réponse :

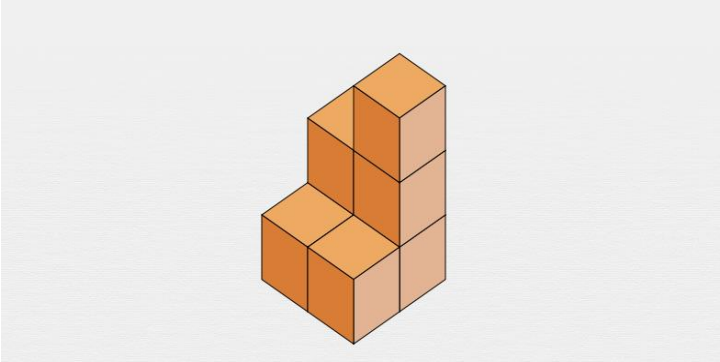

Réponse :

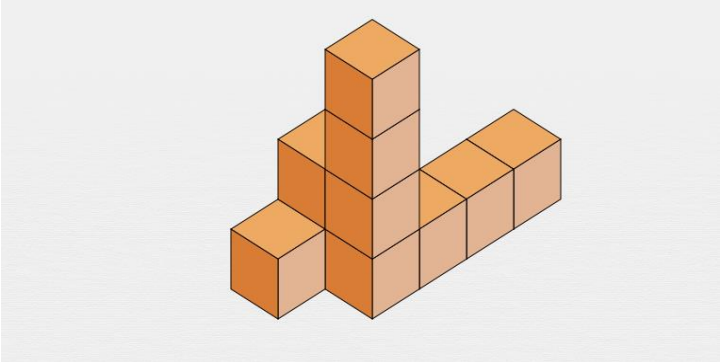

Réponse :