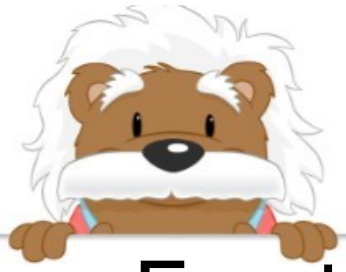

Multiplying Fractions and Numbers

Use the drawing to complete the sentence.

$\frac{1}{2}$ of 2 crayons is _____ crayon

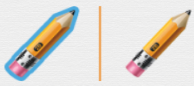

$\frac{1}{3}$ of 3 crayons is _____ crayon

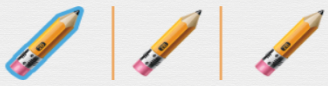

$\frac{1}{3}$ of 9 apples is _____ apples

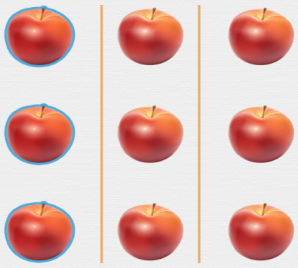

$\frac{1}{2}$ of 10 apples is _____ apples

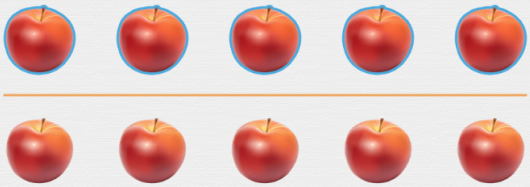

$\frac{1}{2}$ of 4 candies is _____ candies

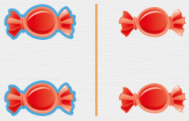

$\frac{1}{2}$ of 6 candies is _____ candies

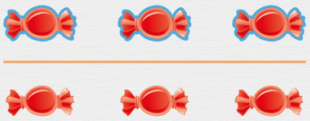