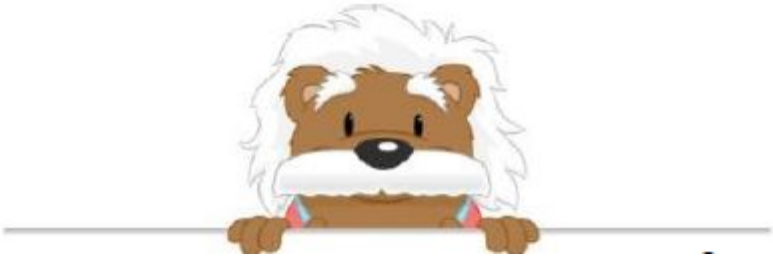

Measuring line segments

How long is each line segment?

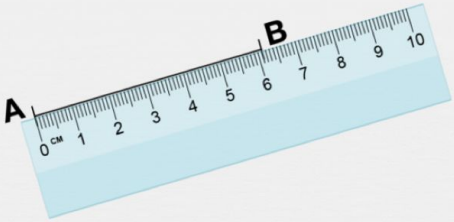

AB = cm

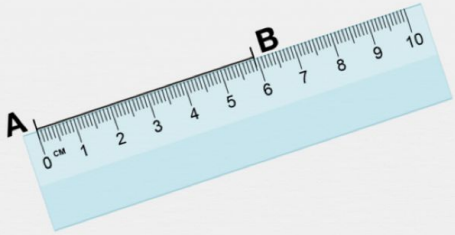

AB = cm

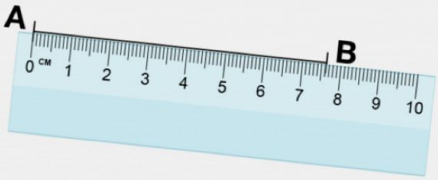

AB = cm

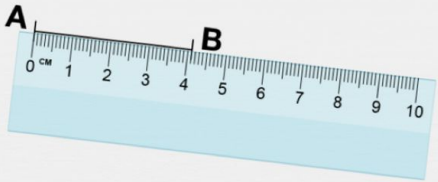

AB = cm

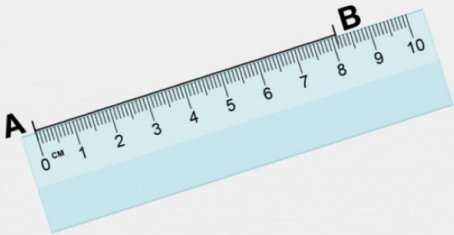

AB = cm

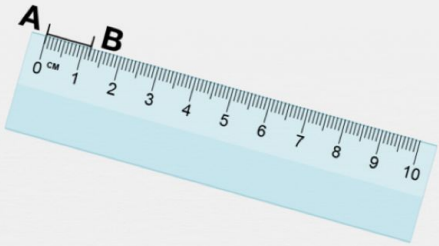

AB = cm

myBlee Math