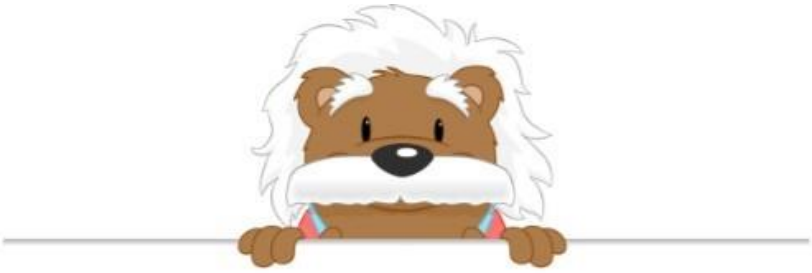

Comprendre le volume : les unités cubes

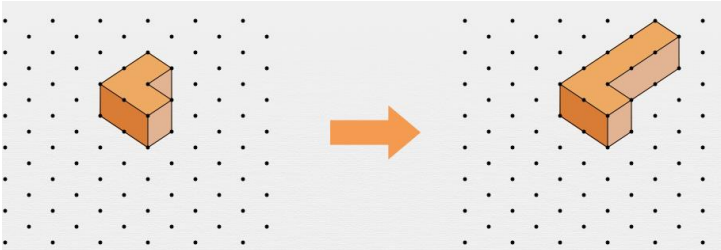

Combien y a-t-il d'unités cubes de plus sur la figure de droite ?

Réponse :

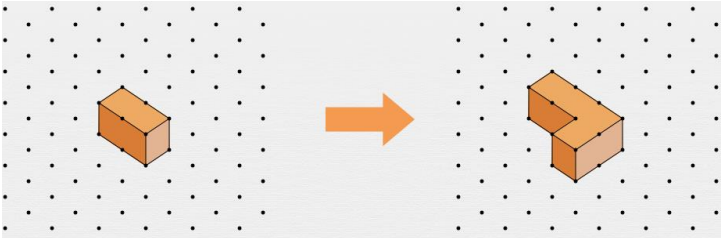

Réponse :

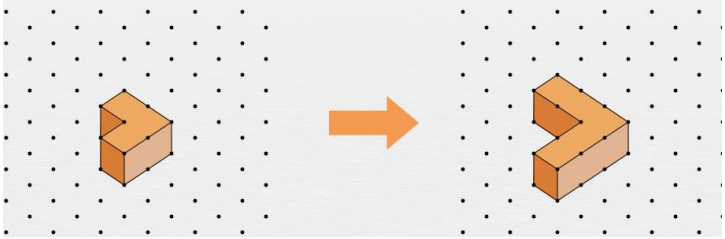

Réponse :

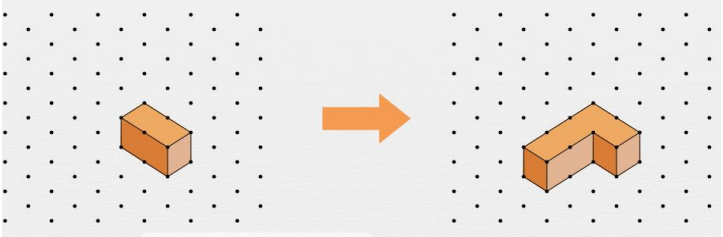

Réponse :

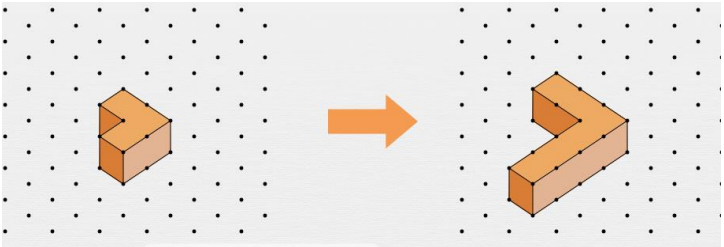

Réponse :

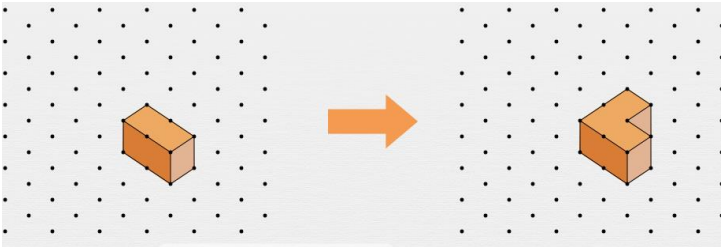

Réponse :