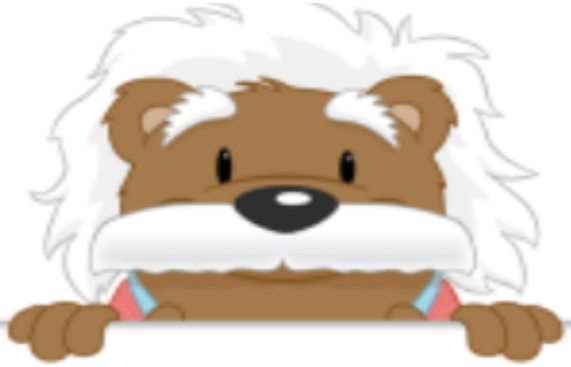

Find the Area

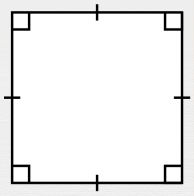

What is the area of this square?

A = a x a

9 cm

A = x

A = cm²

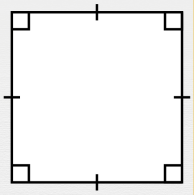

A = a x a

8 cm

A = x

A = cm²

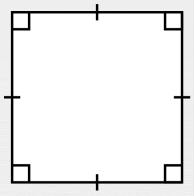

A = a x a

5 cm

A = x

A = cm²

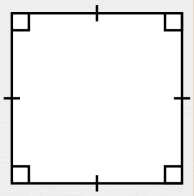

A = a x a

1 cm

A = x

A = cm²

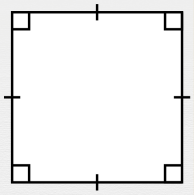

A = a x a

6 cm

A = x

A = cm²

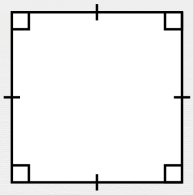

A = a x a

3 cm

A = x

A = cm²

myBlee Math