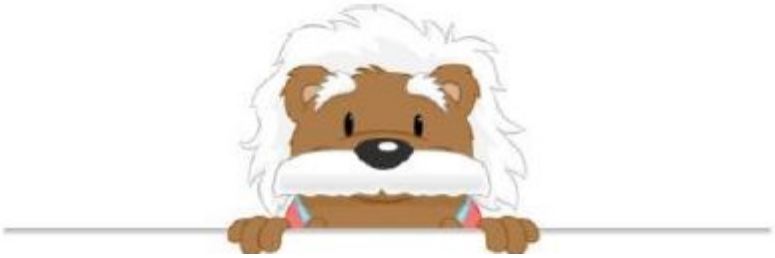

Quadrilaterals

Correctly place the geometric symbols on each shape

The rectangle

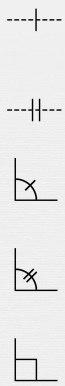

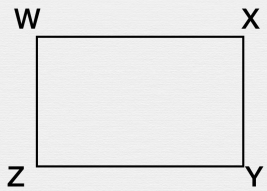

The parallelogram

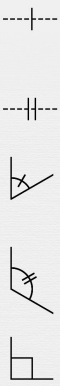

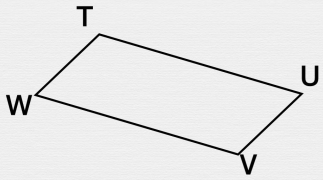

The right-angled trapezoid

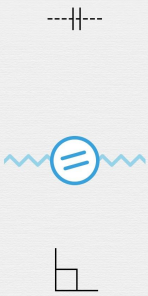

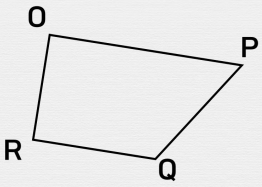

The scalene trapezoid

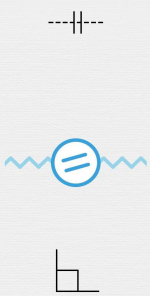

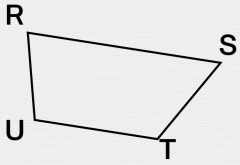

The rhombus

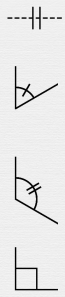

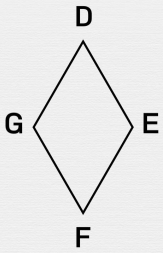

The isosceles trapezoid

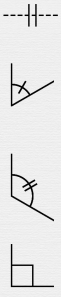

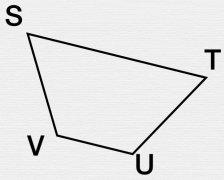

myBlee Math