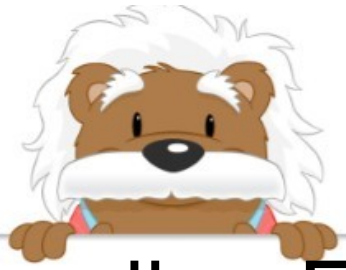

Understanding Fractions

Color the correct number of parts to match the fraction.

Color $\frac{5}{8}$ of this figure.

Color $\frac{3}{5}$ of this figure.

Color $\frac{2}{5}$ of this figure.

Color $\frac{3}{6}$ of this figure.

Color $\frac{2}{7}$ of this figure.

Color $\frac{4}{8}$ of this figure.