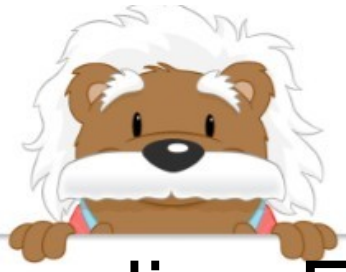

Understanding Fractions

Read the sentence, then color in the correct fraction.

Color $\frac{1}{4}$ of the figure.

Color half of the figure.

Color $\frac{3}{4}$ of the figure.

Color $\frac{2}{4}$ of the figure.

Color a quarter of the figure.

Color $\frac{4}{4}$ of the figure.