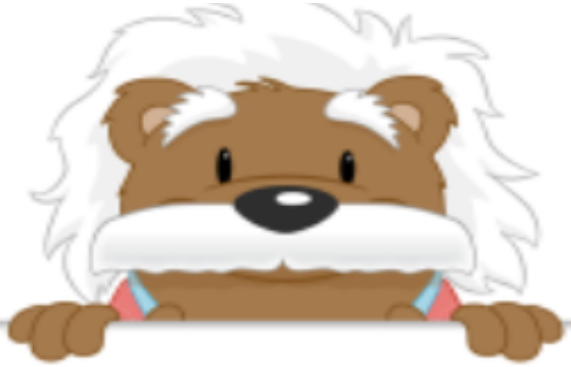

Find the Area

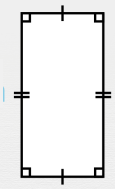

What is the area of this rectangle?

A = w x h

A = x

A = cm²

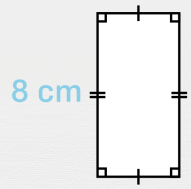

A = w x h

A = x

A = cm²

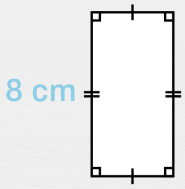

A = w x h

A = x

A = cm²

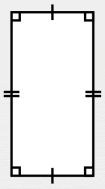

A = w x h

A = x

A = cm²

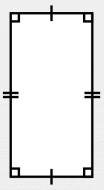

A = w x h

A = x

A = cm²

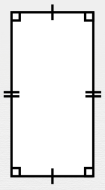

A = w x h

A = x

A = cm²

myBlee Math