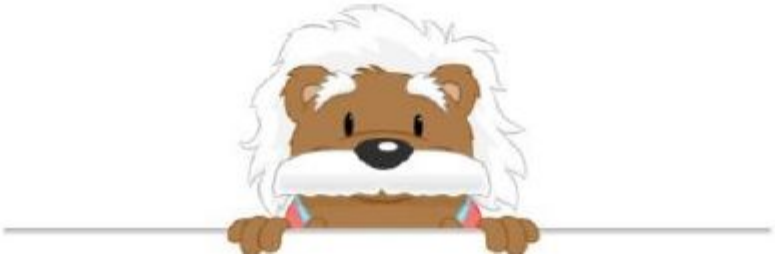

Volumes of Cubes and Boxes

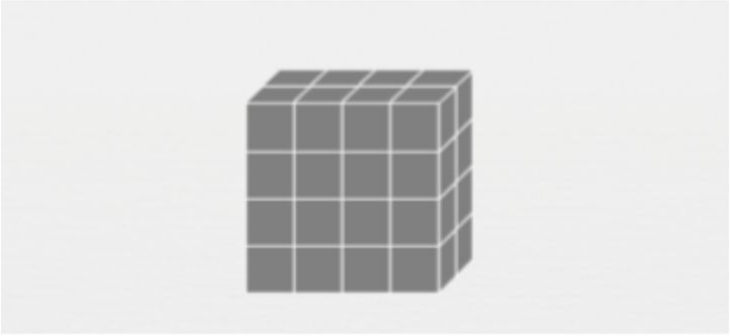

Write how many individual cubic units are in each figure

Answer:

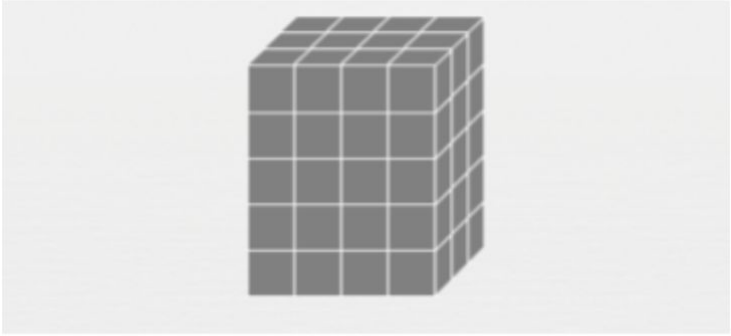

Answer:

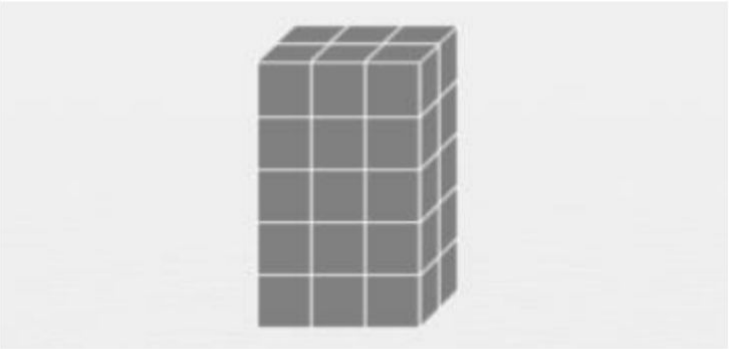

Answer:

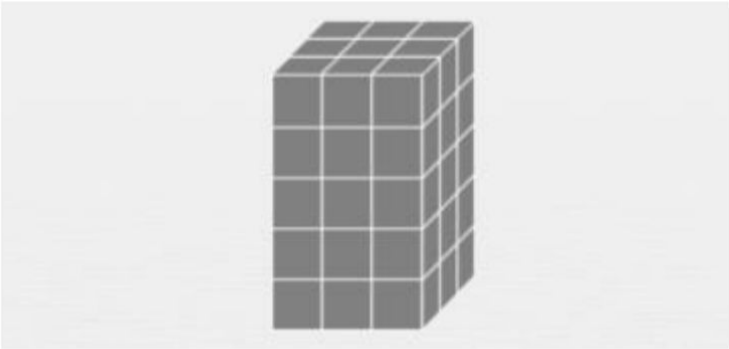

Answer:

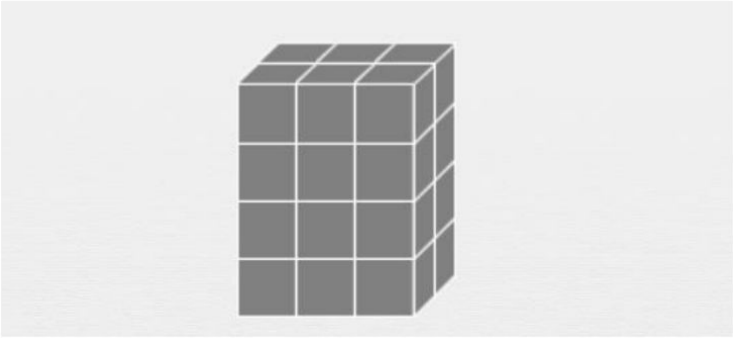

Answer:

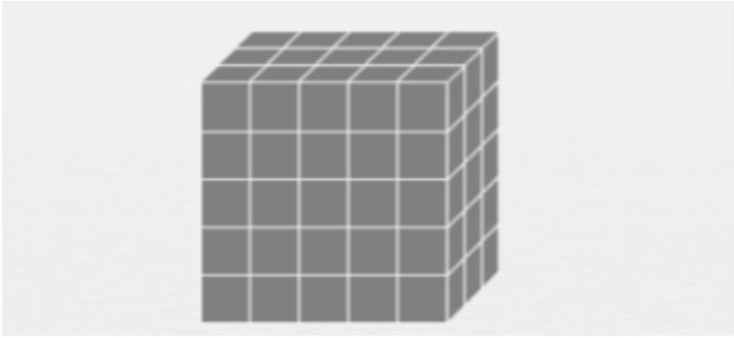

Answer: