





Comprendre la division

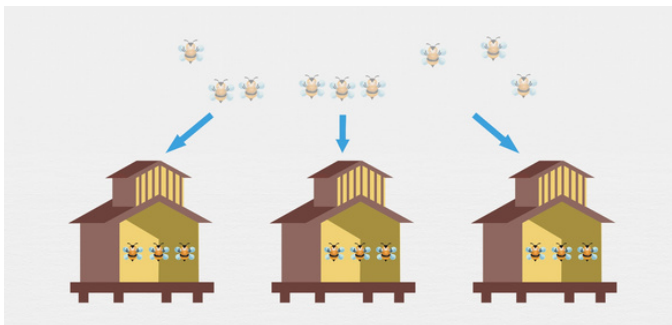
Complète les divisions qui décrivent les images




9 pommes dans 3 paniers = 3 pommes par panier

$$9 \div \square = \square$$



8 billes dans 4 sacs = 2 billes par sac

$$8 \div \square = \square$$


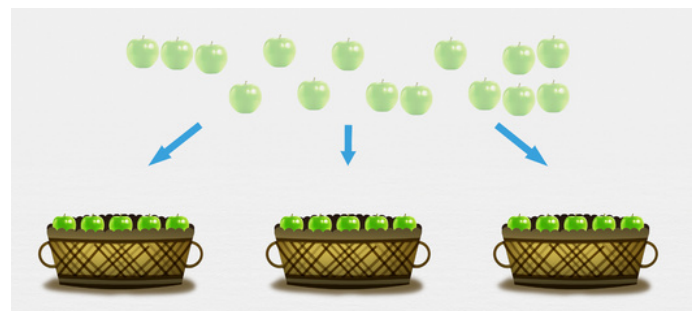
9 abeilles dans 3 ruches = 3 abeilles par ruche

$$9 \div \square = \square$$


9 graines pour 3 oiseaux = 3 graines par oiseau

$$9 \div \square = \square$$


4 billes dans 2 sacs = 2 billes par sac

$$4 \div \square = \square$$


15 pommes dans 3 paniers = 5 pommes par panier

$$15 \div \square = \square$$