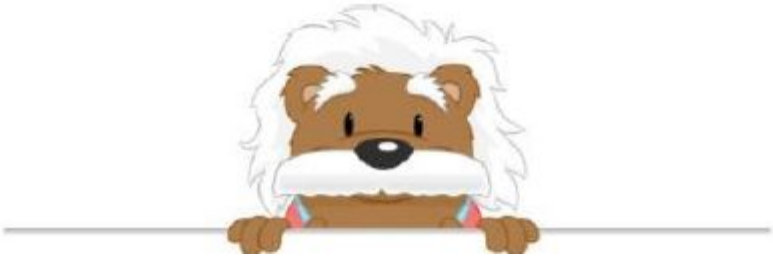

# Line Graphs

Circle the X that matches the sentence

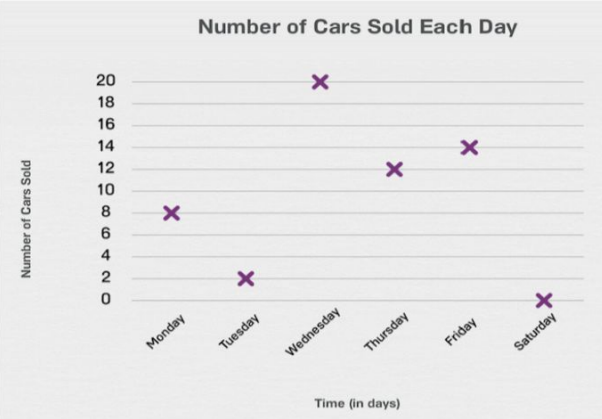


14 cars were sold on Friday

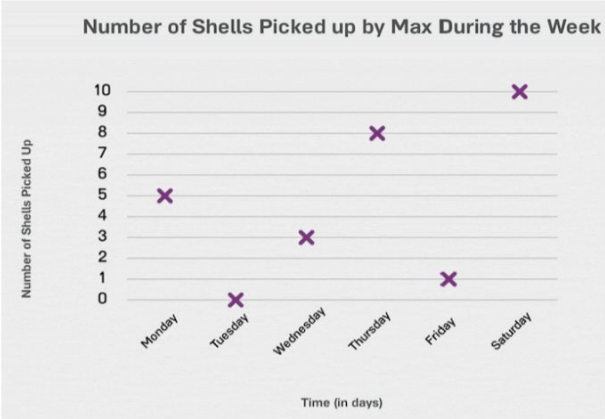


Max collected 1 shells on Friday

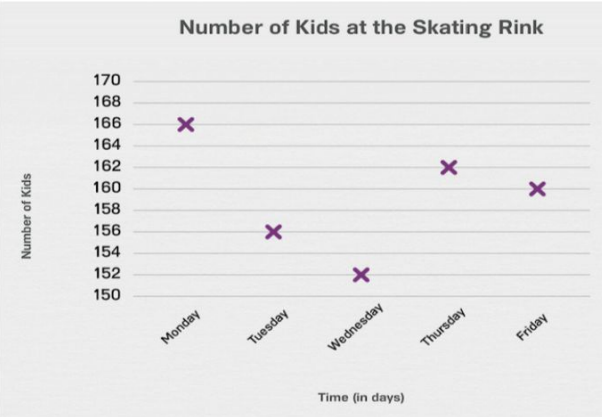


162 kids went to daycare on Thursday

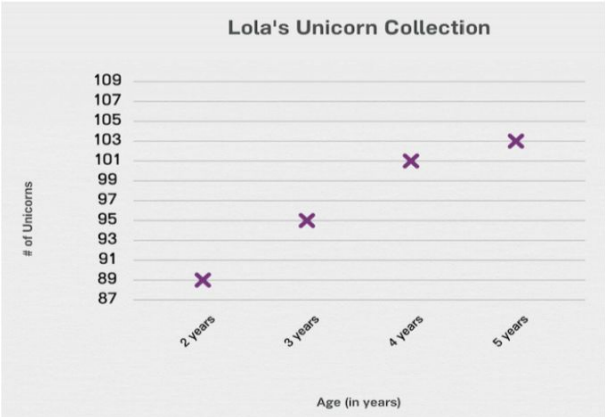


Lola was 103cm when she was 5 years old

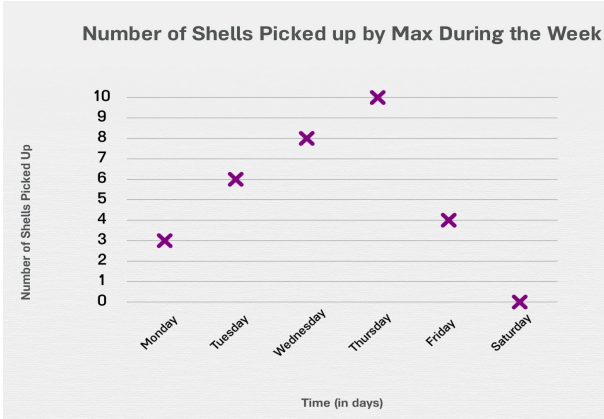


Max collected 4 shells on Friday

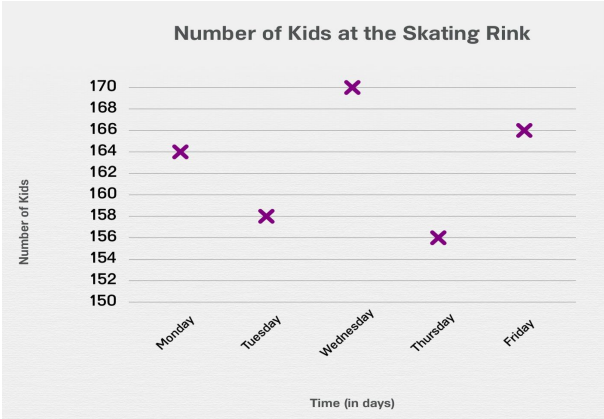


158 kids went to daycare on Tuesday

myBlee Math