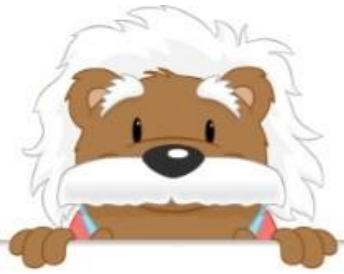

Reconnaître des figures

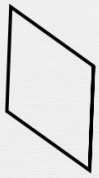

Quel est le nom de chaque figure ? Entoure la bonne réponse.

carré | cercle | segment
losange | triangle | rectangle

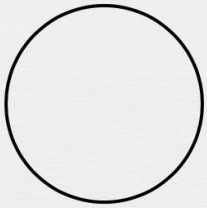

carré | cercle | segment
losange | triangle | rectangle

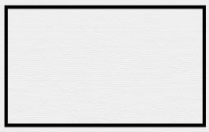

carré | cercle | segment
losange | triangle | rectangle

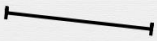

carré | cercle | segment
losange | triangle | rectangle

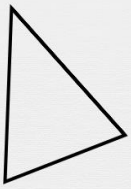

carré | cercle | segment
losange | triangle | rectangle

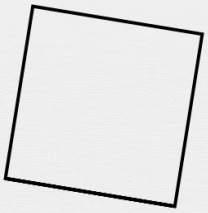

carré | cercle | segment
losange | triangle | rectangle