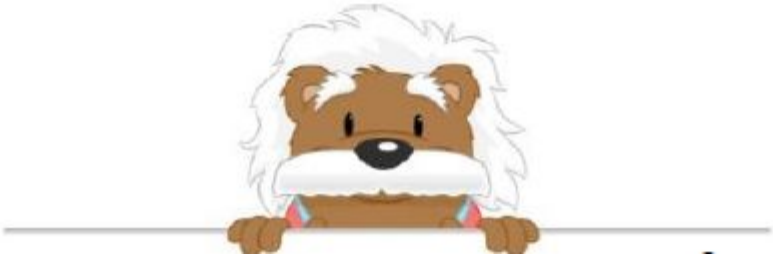

Understanding Area and Perimeter

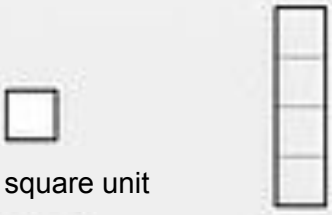

Find the areas of the given shapes

One square unit

Area = square units

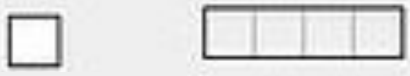

One square unit

Area = square units

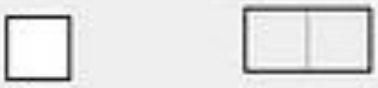

One square unit

Area = square units

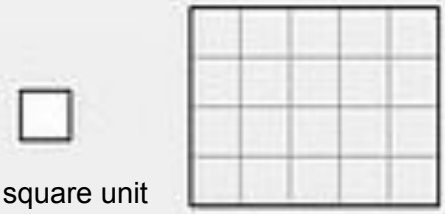

One square unit

Area = square units

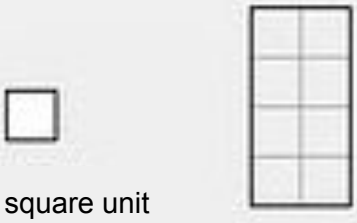

One square unit

Area = square units

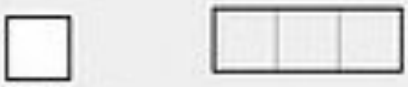

One square unit

Area = square units

myBlee Math